Inches on Ruler
Eighths and Sixteenths
Math Worksheet 3

Length
Measurement

Name:_____

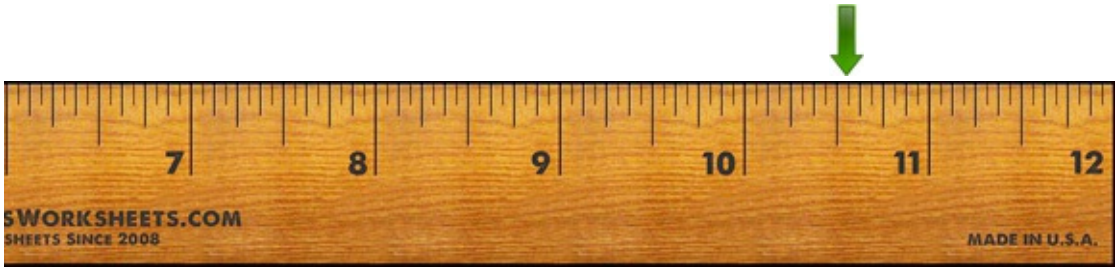

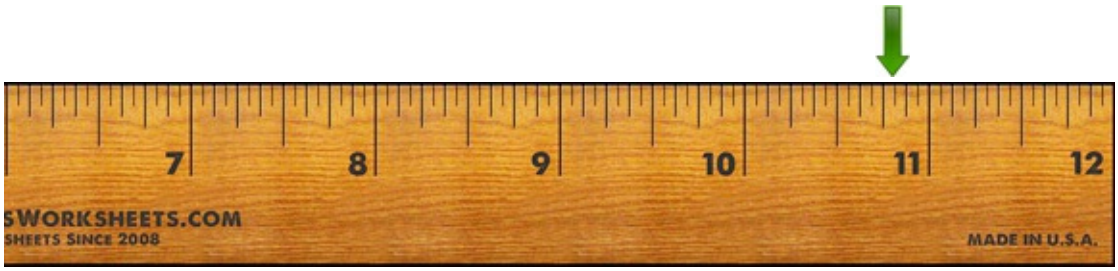

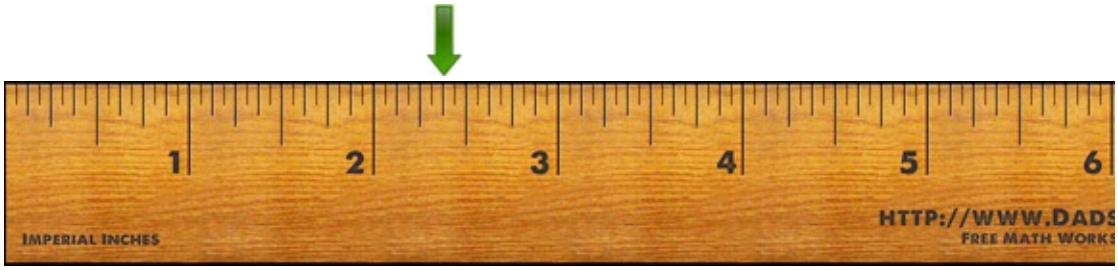

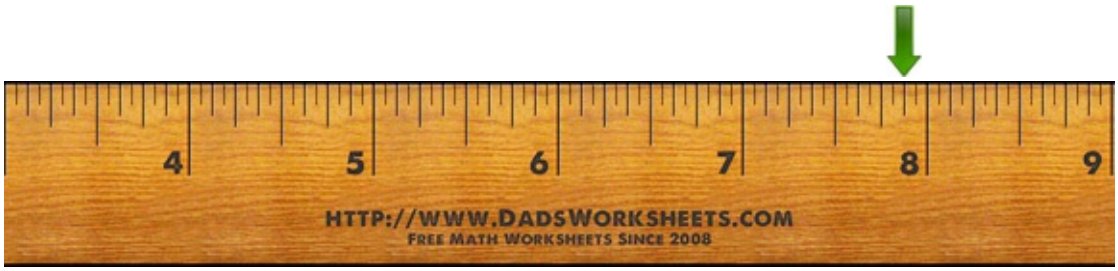

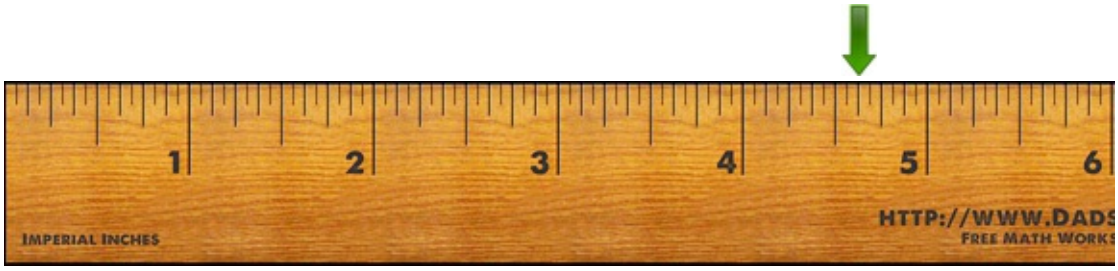

What measurement is the arrow showing on the ruler?

Copyright © 2008-2019 DadsWorksheets.com
These Math Worksheets are provided for personal, homeschool or classroom use.

DadsWorksheets.com

Inches on Ruler
Eighths and Sixteenths
Math Worksheet 3

Length
Measurement

Name: **Answer Key**

What measurement is the arrow showing on the ruler?

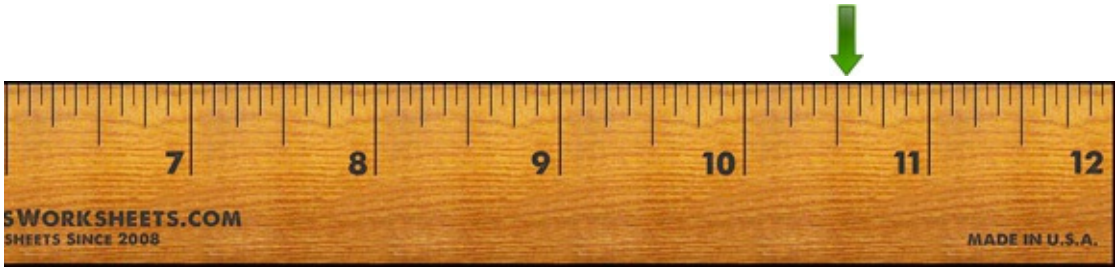

$10\frac{9}{16}$ in

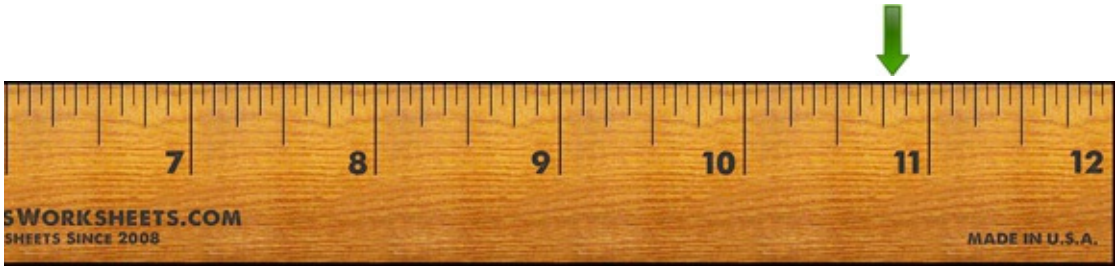

$10\frac{13}{16}$ in

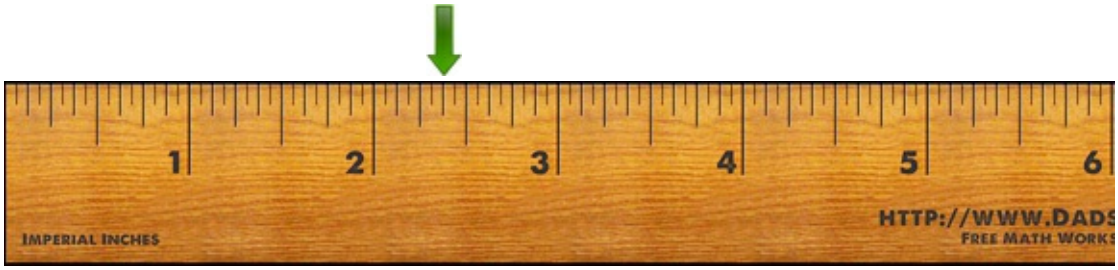

$2\frac{3}{8}$ in

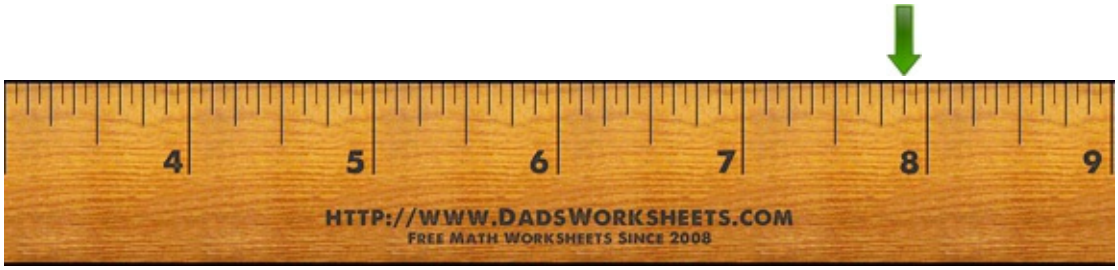

$7\frac{7}{8}$ in

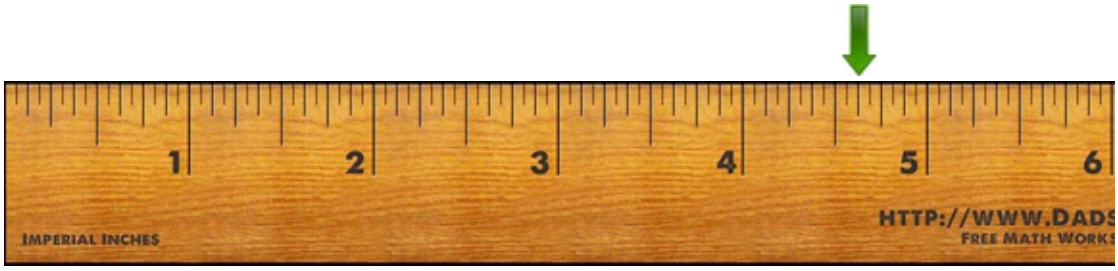

$4\frac{5}{8}$ in

Copyright © 2008-2019 DadsWorksheets.com
These Math Worksheets are provided for personal, homeschool or classroom use.

DadsWorksheets.com