Millimeters on Ruler
Wholes and Halves 1
Math Worksheet 1

Length Measurement

Name:_____

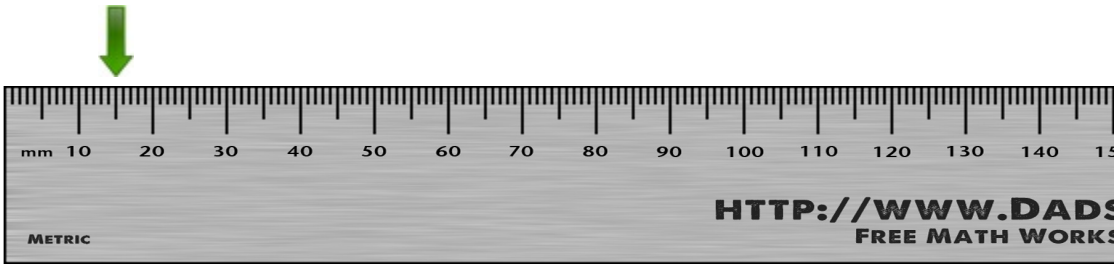

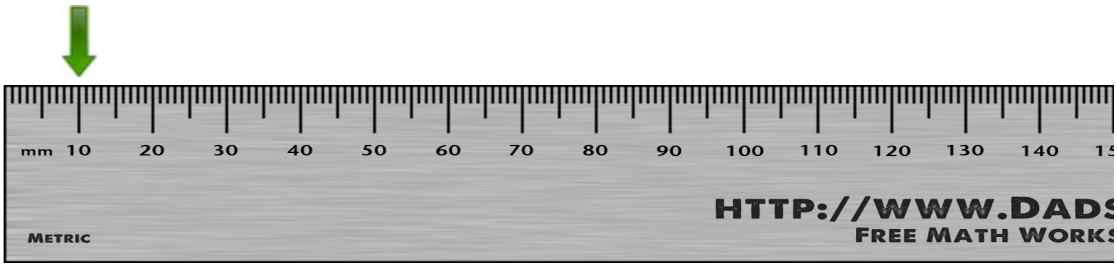

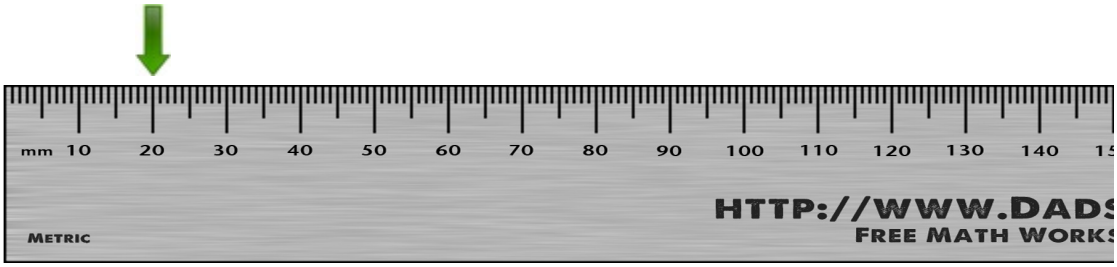

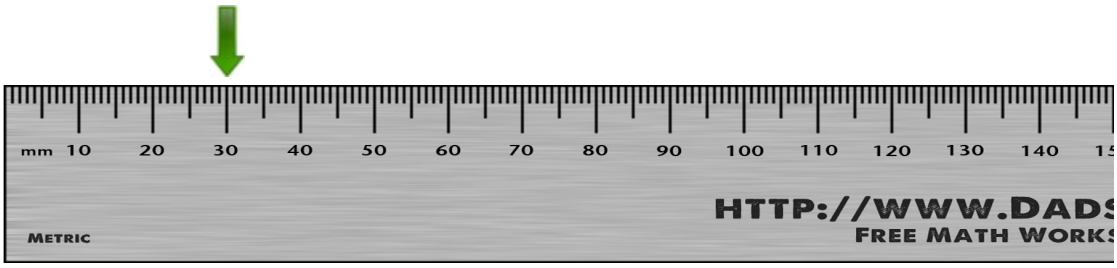

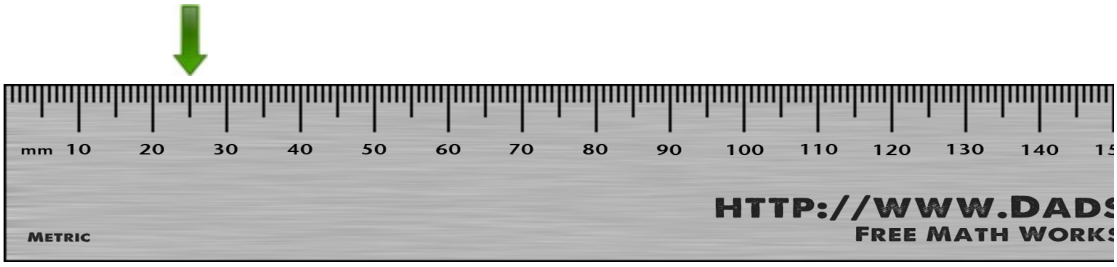

What measurement is the arrow showing on the ruler?

Copyright © 2008-2019 DadsWorksheets.com
These Math Worksheets are provided for personal, homeschool or classroom use.

DadsWorksheets.com

Millimeters on Ruler
Wholes and Halves 1
Math Worksheet 1

Length Measurement

Name: Answer Key

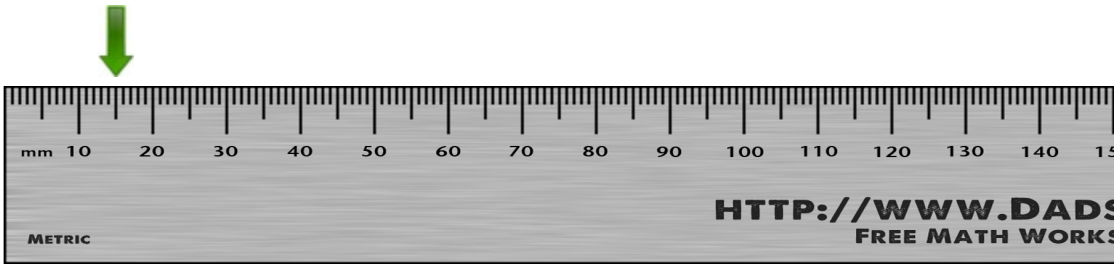

What measurement is the arrow showing on the ruler?

15.0 mm

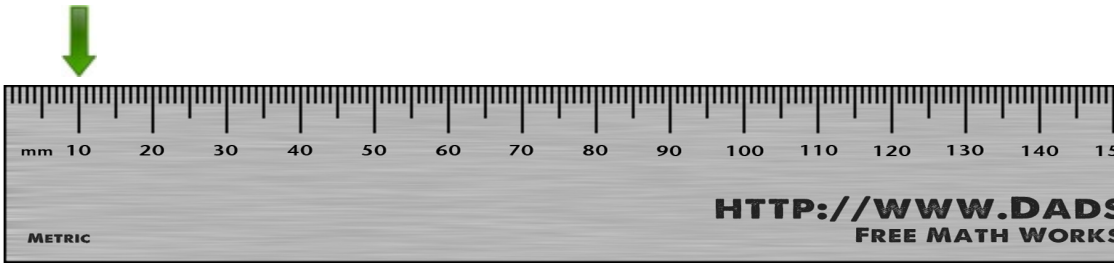

10.0 mm

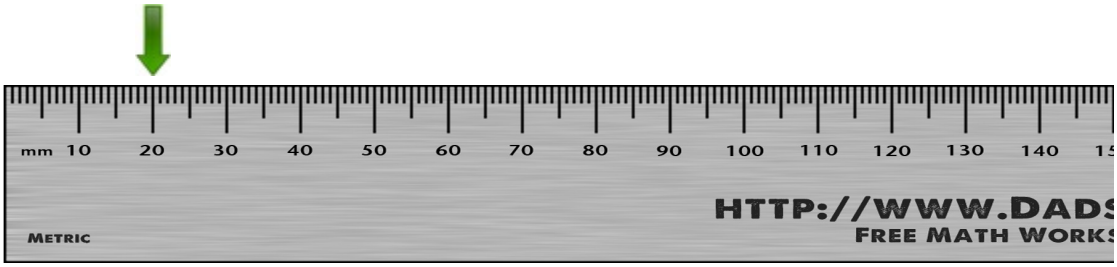

20.0 mm

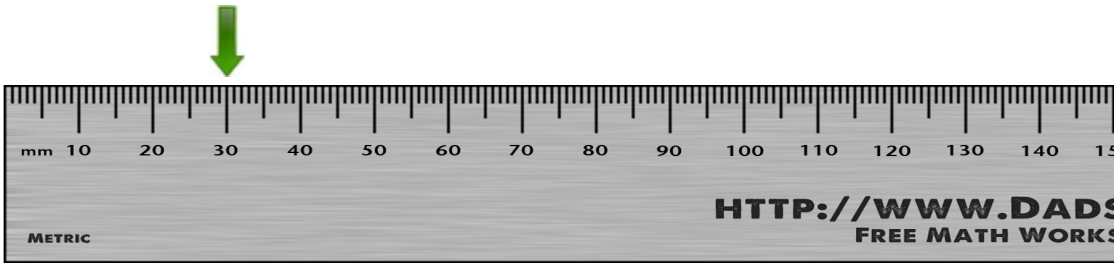

30.0 mm

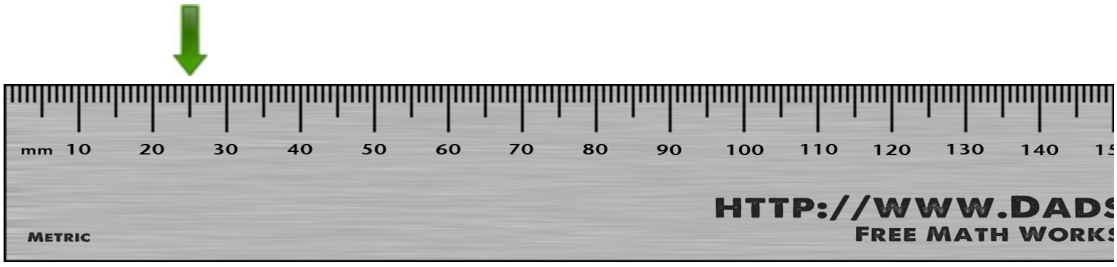

25.0 mm

Copyright © 2008-2019 DadsWorksheets.com
These Math Worksheets are provided for personal, homeschool or classroom use.

DadsWorksheets.com